# 4th Grade Worksheet Bundle:

## Volume Two

Printable math, reading, and literacy worksheets from Edmentum Exact Path.

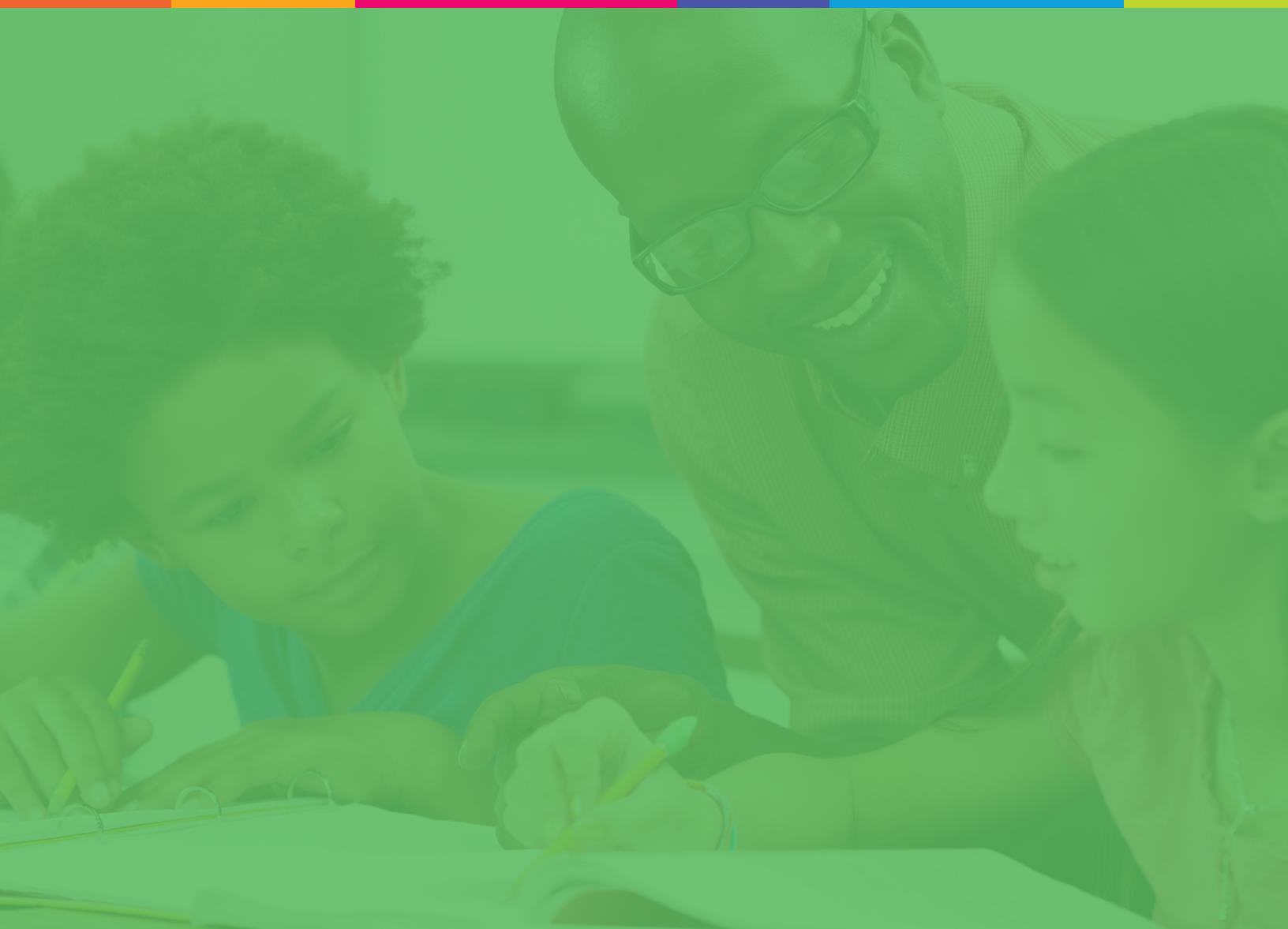

# Math Activities

# Asteroid Assessment

**Activity Sheet**

Name: _____ Class: _____

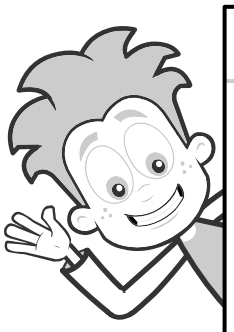

Convert each customary unit of length.

**Customary Units of Length**

- 1 foot (ft) = 12 inches (in.)
- 1 yard (yd) = 3 feet (ft) or 36 inches (in.)
- 1 mile (mi) = 5,280 feet (ft)

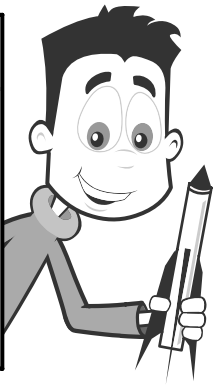

1. 5 ft = _____ in.
2. 18 yd = _____ ft
3. 5 mi = _____ ft
4. 30 yd = _____ in.
5. 6 ft = _____ in.
6. 12 ft = _____ in.
7. 3 mi = _____ ft
8. 220 yd = _____ ft
9. 2,000 ft = _____ in.
10. 100 yd = _____ in.

Answer each question.

11. How can you find the number of yards in 5 miles?

_____

_____

_____

12. How can you find the number of inches in 5 miles?

_____

_____

_____

© Edmentum

# Asteroid Assessment - Answer Key

**Activity Sheet**

Name: _____ Class: _____

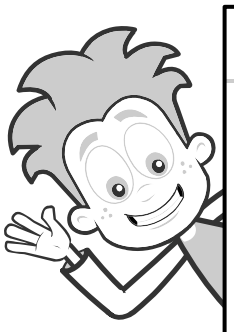

Convert each customary unit of length.

**Customary Units of Length**

- 1 foot (ft) = 12 inches (in.)
- 1 yard (yd) = 3 feet (ft) or 36 inches (in.)
- 1 mile (mi) = 5,280 feet (ft)

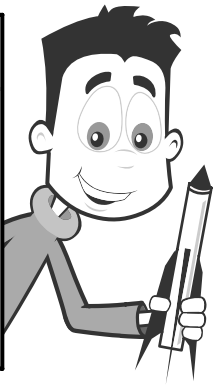

1. 5 ft = **60** in.
2. 18 yd = **54** ft
3. 5 mi = **26,400** ft
4. 30 yd = **1,080** in.
5. 6 ft = **72** in.
6. 12 ft = **144** in.
7. 3 mi = **15,840** ft
8. 220 yd = **660** ft
9. 2,000 ft = **24,000** in.
10. 100 yd = **3,600** in.

Answer each question.

11. How can you find the number of yards in 5 miles?

**Multiply 5 miles by 5,280 to find the number of feet, 26,400. Divide 26,400 by 3 to find the number of yards, 8,800.**

**Sample Answer**

12. How can you find the number of inches in 5 miles?

**Multiply 5 miles by 5,280 to find the number of feet, 26,400. Multiply 26,400 by 12 to find the number of inches, 316,800.**

© Edmentum

# Cosmic Cash
**Activity Sheet**

Name: _____ Class: _____

*Granny is trying to figure out how much she spent at the grocery store, but her receipts have been ripped.*
*Help her match the top and bottom of the receipts by drawing a line between the matching pieces.*

| | |
|---|---|
| Potatoes | $1.49 |
| Cauliflower | $1.19 |

| | |
|---|---|
| Milk | $2.28 |
| Yogurts | $2.09 |

| | |
|---|---|
| Coffee | $2.47 |
| Bread | $1.15 |

| | |
|---|---|
| Total: | $4.37 |

| | |
|---|---|
| Total: | $3.62 |

| | |
|---|---|
| Total: | $2.68 |

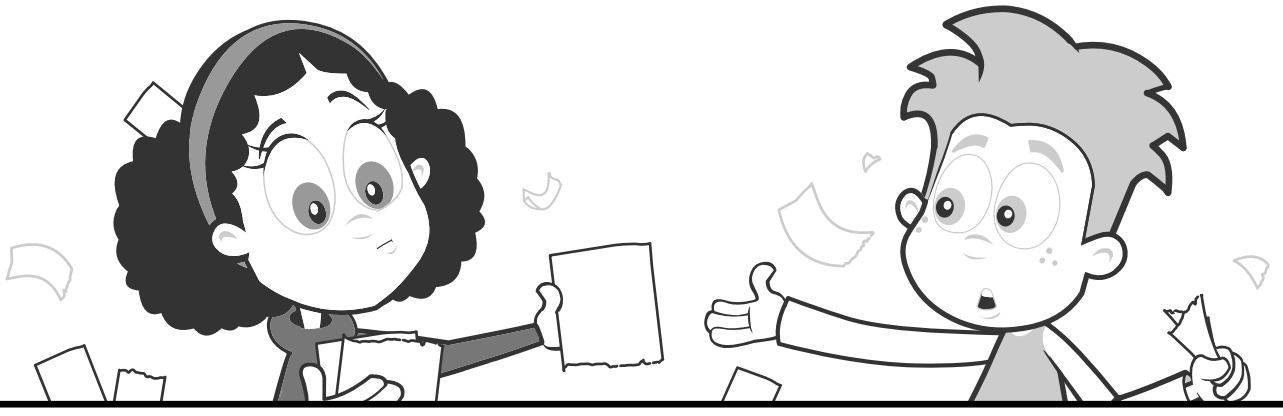

*Match the totals with the change Granny would get from $10.*

| | |
|---|---|
| Total: | $4.37 |

| | |
|---|---|
| Total: | $3.62 |

| | |
|---|---|
| Total: | $2.68 |

| | |
|---|---|
| Change: | $7.32 |

| | |
|---|---|
| Change: | $5.63 |

| | |
|---|---|
| Change: | $6.38 |

© Edmentum

# Cosmic Cash - Answer Key

**Activity Sheet**

Name: _____ Class: _____

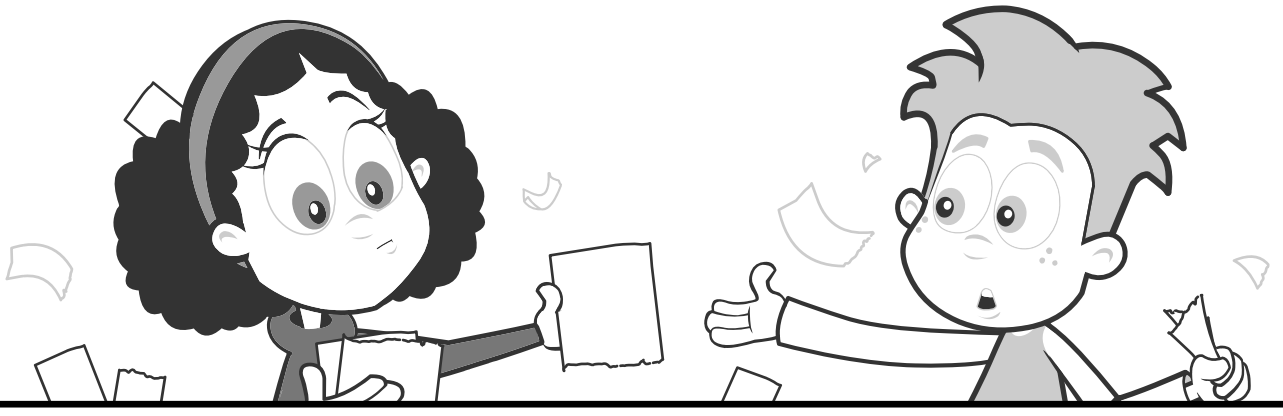

*Granny is trying to figure out how much she spent at the grocery store, but her receipts have been ripped.*
*Help her match the top and bottom of the receipts by drawing a line between the matching pieces.*

| | | | | | |
|---|---|---|---|---|---|
| Potatoes | $1.49 | Milk | $2.28 | Coffee | $2.47 |
| Cauliflower | $1.19 | Yogurts | $2.09 | Bread | $1.15 |

| | | | | | |
|---|---|---|---|---|---|
| Total: | $4.37 | Total: | $3.62 | Total: | $2.68 |

*Match the totals with the change Granny would get from $10.*

| | | | | | |
|---|---|---|---|---|---|
| Total: | $4.37 | Total: | $3.62 | Total: | $2.68 |

| | | | | | |
|---|---|---|---|---|---|
| Change: | $7.32 | Change: | $5.63 | Change: | $6.38 |

© Edmentum

# Geometry Genius
**Activity Sheet**

Name: _____ Class: _____

Draw an example of each of the following.

| point | line | line segment |
|---|---|---|
| | | |
| ray | angle | |
| | | |

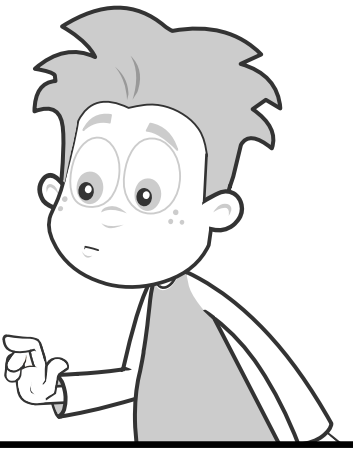

What is the name for the part of the figure shown in black?

| | | **point** |
|---|---|---|
| 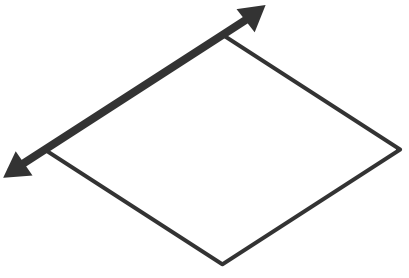 | 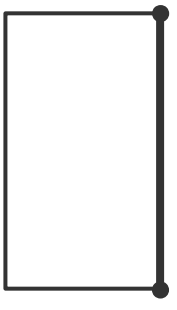 | 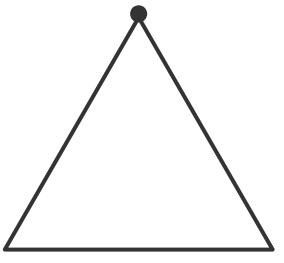 |
| | | |
| 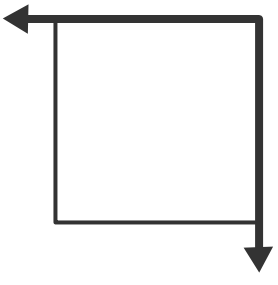 | 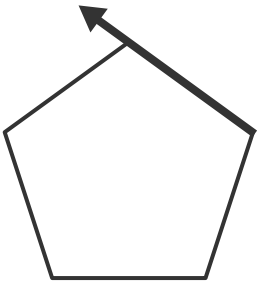 | |

© Edmentum
This may be reproduced for class use within current subscriber institutions.

# Geometry Genius - Answer Key

**Activity Sheet**

Name: _____ Class: _____

Draw an example of each of the following.

| point | line | line segment |
|---|---|---|
| 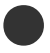 | 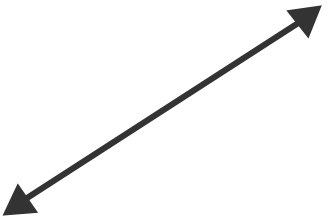 | 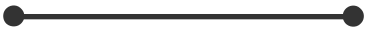 |
| **ray** | **angle** | |
| 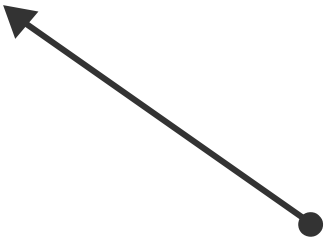 | 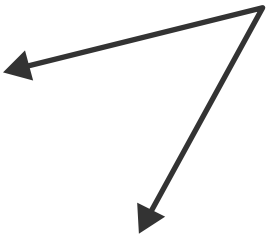 | 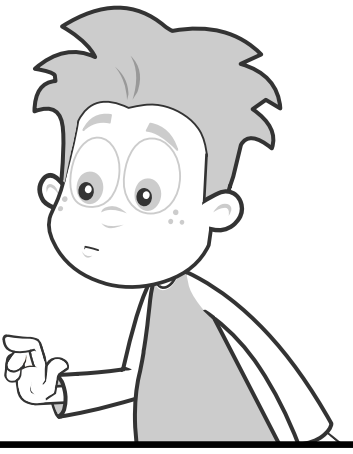 |

What is the name for the part of the figure shown in black?

| **line** | **line segment** | **point** |
|---|---|---|
| 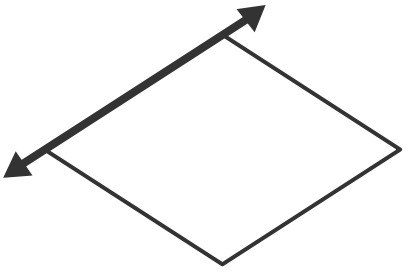 | 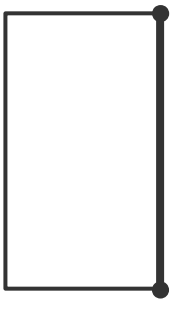 | 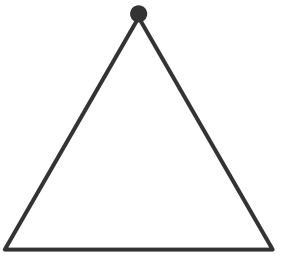 |
| **angle** | **ray** | |
| 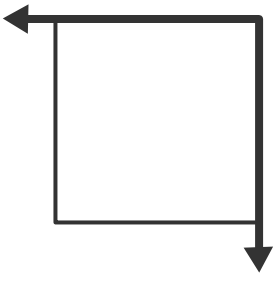 | 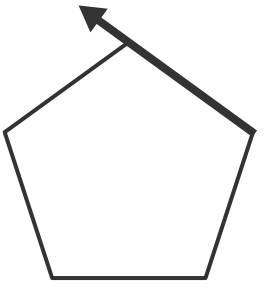 | |

© Edmentum

This may be reproduced for class use within current subscriber institutions.

# Hot Air
**Activity Sheet**

Name: _____ Class: _____

Add the fractions.

1. $\frac{2}{5} + \frac{2}{5} =$ _____
2. $\frac{3}{8} + \frac{4}{8} =$ _____
3. $\frac{3}{4} + \frac{1}{4} =$ _____
4. $\frac{1}{10} + \frac{6}{10} =$ _____
5. $\frac{30}{100} + \frac{17}{100} =$ _____
6. $\frac{4}{12} + \frac{3}{12} =$ _____
7. $\frac{1}{5} + \frac{2}{5} =$ _____
8. $\frac{3}{8} + \frac{2}{8} =$ _____
9. $\frac{8}{12} + \frac{3}{12} =$ _____
10. $\frac{1}{10} + \frac{2}{10} =$ _____
11. $\frac{1}{5} + \frac{3}{5} =$ _____
12. $\frac{1}{8} + \frac{5}{8} =$ _____

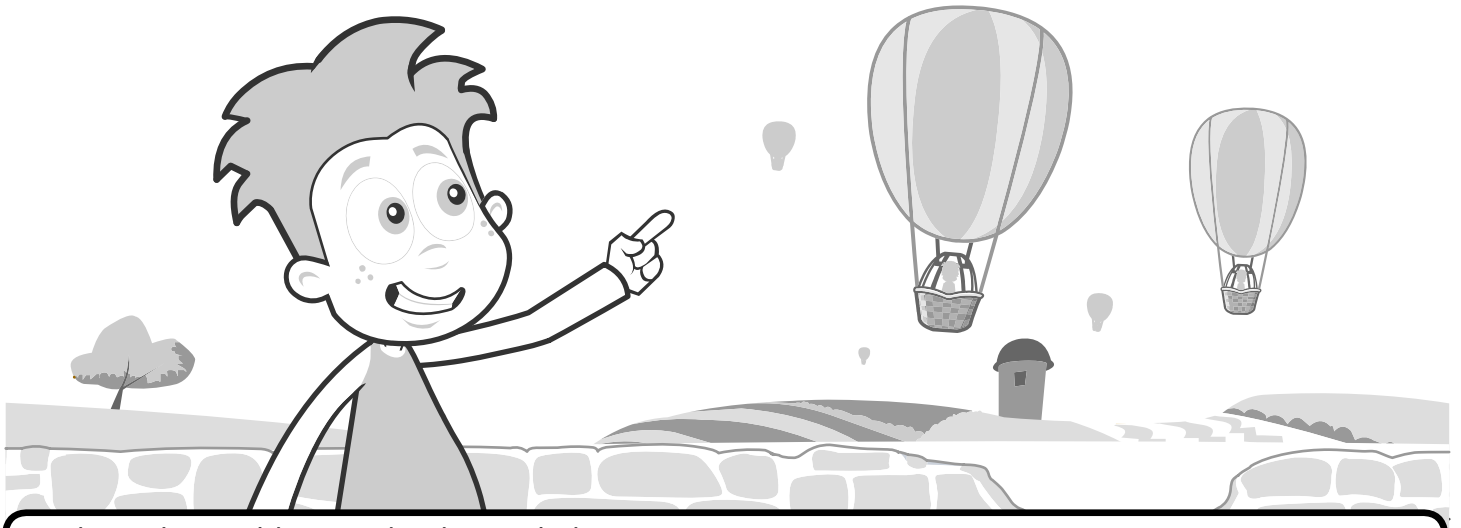

Look at the problem and solution below.
Explain what is wrong.

13. $\frac{1}{6} + \frac{3}{6} = \frac{4}{12}$

_____

_____

© Edmentum

# Hot Air - Answer Key

**Activity Sheet**

Name: _____ Class: _____

Add the fractions.

1. $\frac{2}{5} + \frac{2}{5} = \frac{4}{5}$
2. $\frac{3}{8} + \frac{4}{8} = \frac{7}{8}$
3. $\frac{3}{4} + \frac{1}{4} = \frac{4}{4}$
4. $\frac{1}{10} + \frac{6}{10} = \frac{7}{10}$
5. $\frac{30}{100} + \frac{17}{100} = \frac{47}{100}$
6. $\frac{4}{12} + \frac{3}{12} = \frac{7}{12}$
7. $\frac{1}{5} + \frac{2}{5} = \frac{3}{5}$
8. $\frac{3}{8} + \frac{2}{8} = \frac{5}{8}$
9. $\frac{8}{12} + \frac{3}{12} = \frac{11}{12}$
10. $\frac{1}{10} + \frac{2}{10} = \frac{3}{10}$
11. $\frac{1}{5} + \frac{3}{5} = \frac{4}{5}$
12. $\frac{1}{8} + \frac{5}{8} = \frac{6}{8}$

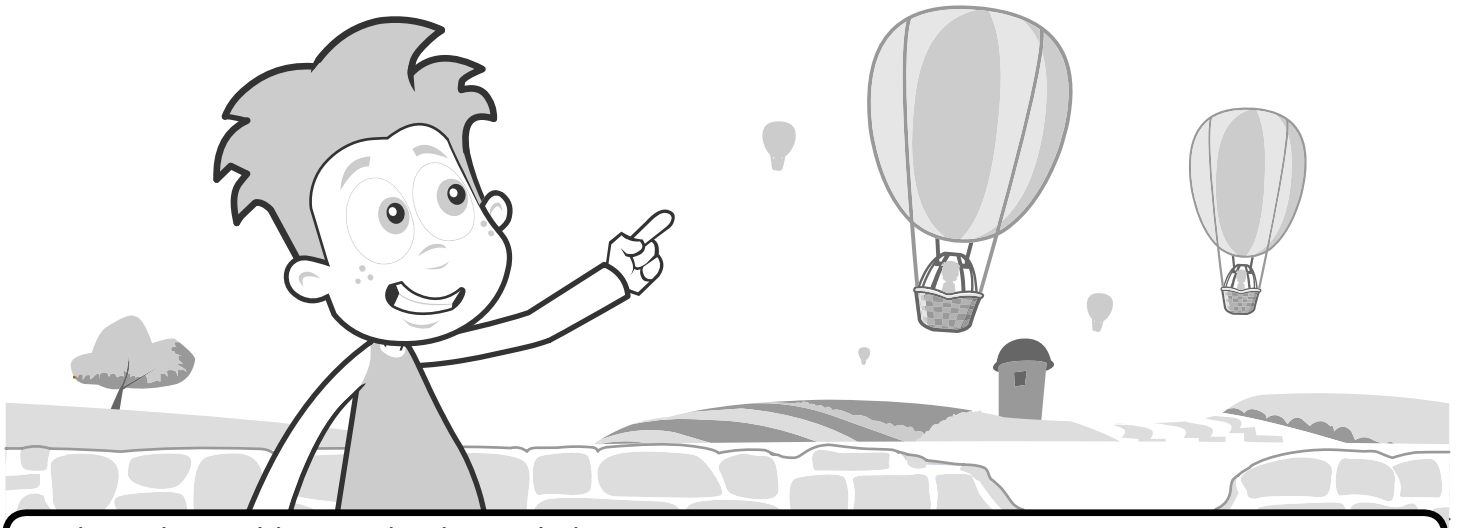

Look at the problem and solution below.
Explain what is wrong.

13. $\frac{1}{6} + \frac{3}{6} = \frac{4}{12}$

**You should add numerators only.**

**The denominator should stay the same.**

© Edmentum

# Sandy Segments

**Activity Sheet**

Name: _____ Class: _____

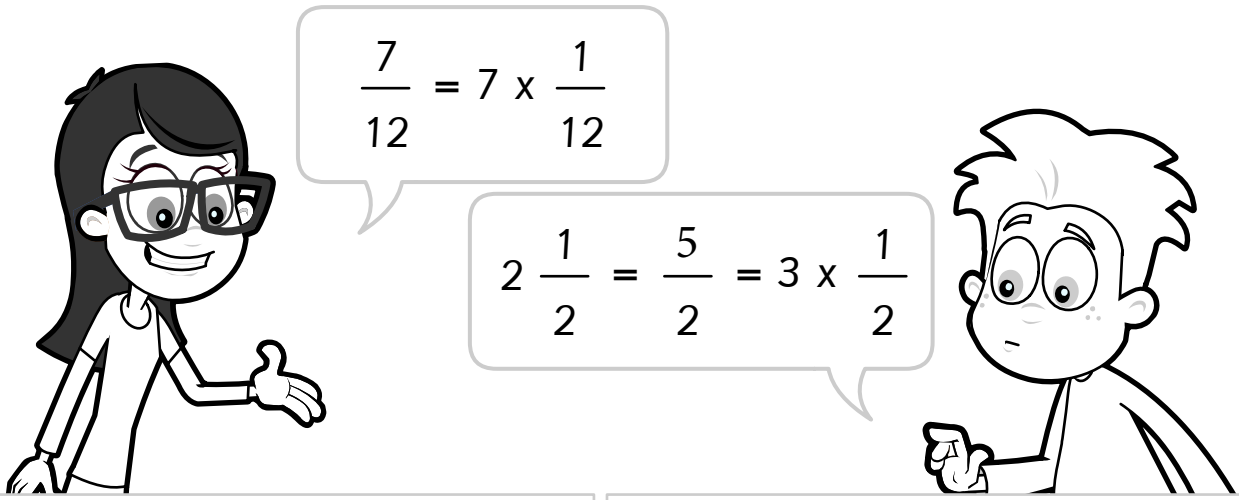

Any fraction can be written as the product of a whole number and a unit fraction.
Write each fraction as the product of a whole number and a unit fraction.

1. $\frac{5}{8}$
2. $\frac{9}{10}$
3. $\frac{3}{5}$
4. $\frac{2}{4}$
5. $\frac{2}{3}$
6. $\frac{11}{12}$
7. $\frac{13}{10}$
8. $\frac{9}{4}$
9. $\frac{17}{5}$
10. $3\frac{1}{8}$
11. $1\frac{3}{4}$
12. $2\frac{7}{10}$

© Edmentum

# Sandy Segments - Answer Key

**Activity Sheet**

Name: _____ Class: _____

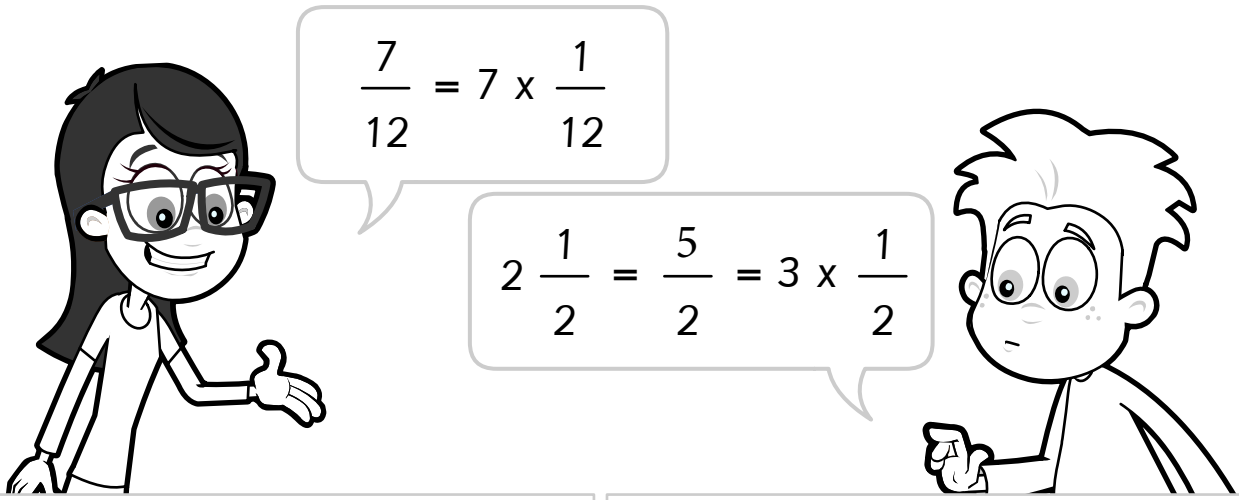

Any fraction can be written as the product of a whole number and a unit fraction.
Write each fraction as the product of a whole number and a unit fraction.

**1** $\frac{5}{8} = 5 \times \frac{1}{8}$

**2** $\frac{9}{10} = 9 \times \frac{1}{10}$

**3** $\frac{3}{5} = 3 \times \frac{1}{5}$

**4** $\frac{2}{4} = 2 \times \frac{1}{4}$

**5** $\frac{2}{3} = 2 \times \frac{1}{3}$

**6** $\frac{11}{12} = 11 \times \frac{1}{12}$

**7** $\frac{13}{10} = 13 \times \frac{1}{10}$

**8** $\frac{9}{4} = 9 \times \frac{1}{4}$

**9** $\frac{17}{5} = 17 \times \frac{1}{5}$

**10** $3\frac{1}{8} = \frac{25}{8} = 25 \times \frac{1}{8}$

**11** $1\frac{3}{4} = \frac{7}{4} = 7 \times \frac{1}{4}$

**12** $2\frac{7}{10} = \frac{27}{10} = 27 \times \frac{1}{10}$

© Edmentum

# The Tee Degrees

**Activity Sheet**

Name: _____ Class: _____

Sten and Chip are not having much luck with their putting.
Help them to find the following angles.

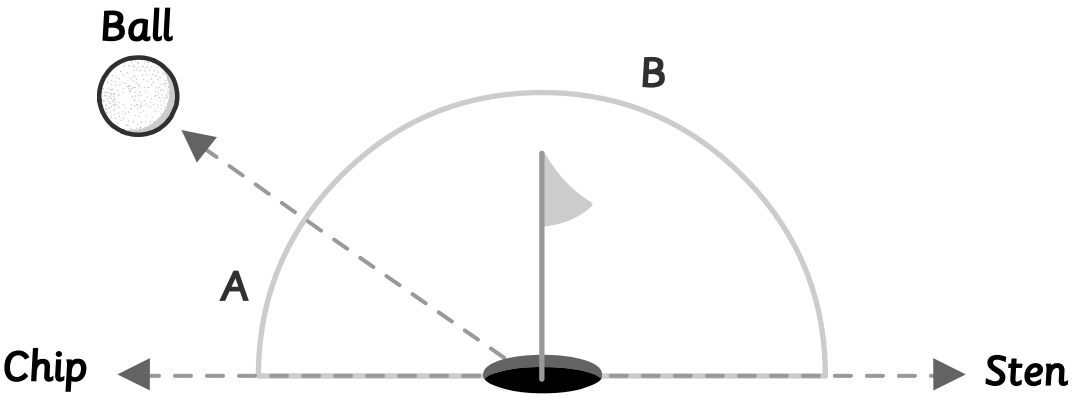


Angle A measures _____°.  Angle B measures _____°.

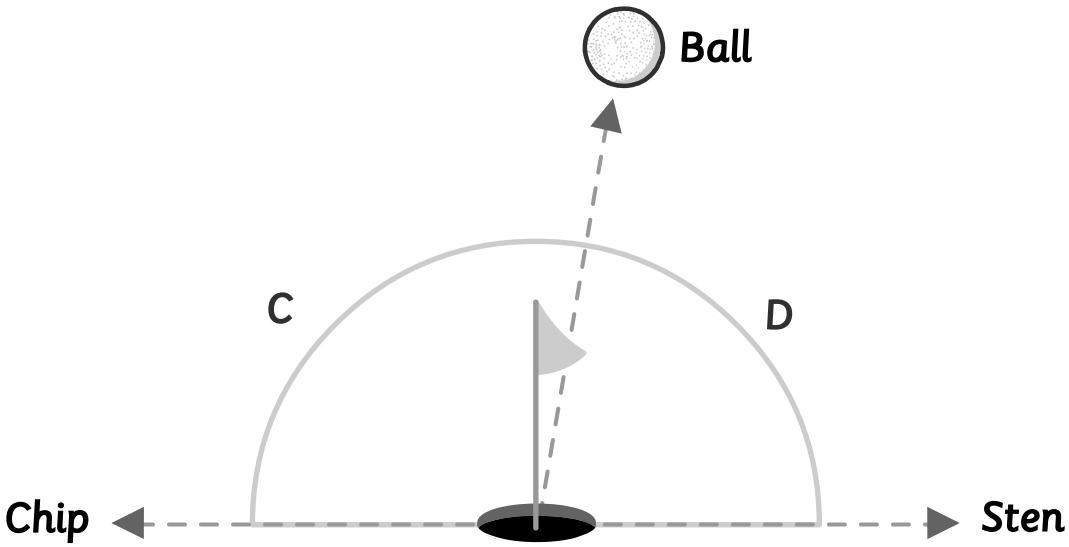


Angle C measures _____°.  Angle D measures _____°.

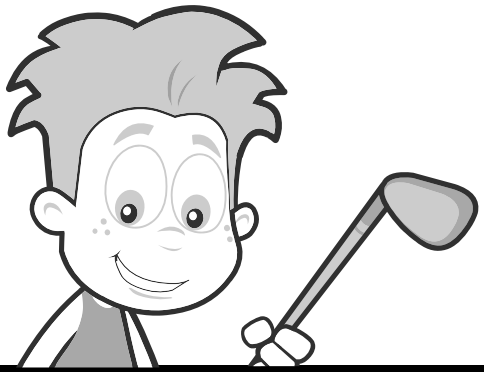

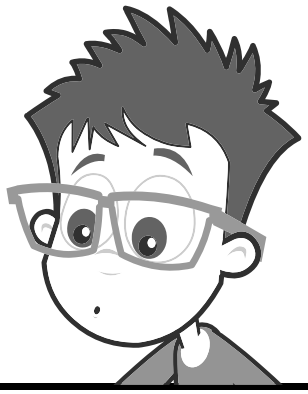

© Edmentum

# The Tee Degrees - Answer Key

**Activity Sheet**

Name: _____ Class: _____

Sten and Chip are not having much luck with their putting.
Help them to find the following angles.

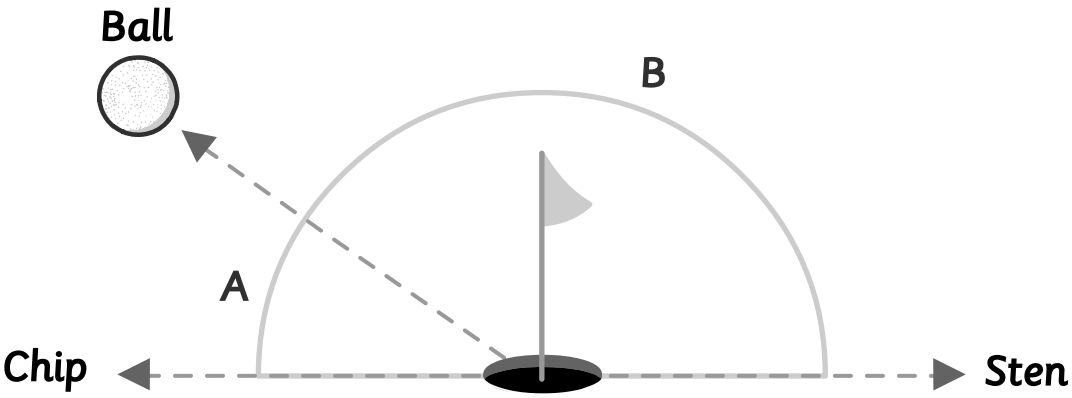


Angle A measures **35°**. Angle B measures **145°**.

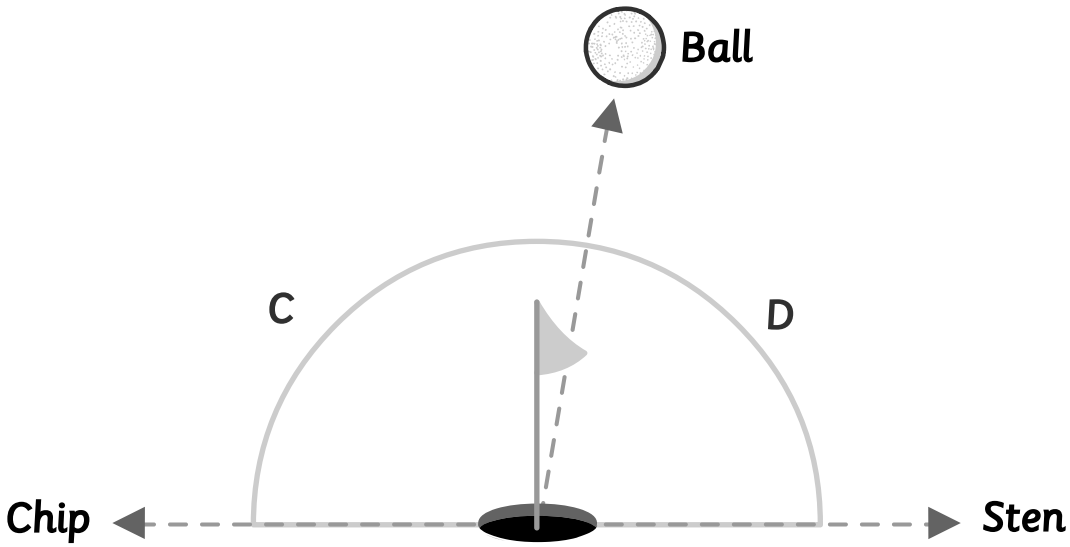


Angle C measures **100°**. Angle D measures **80°**.

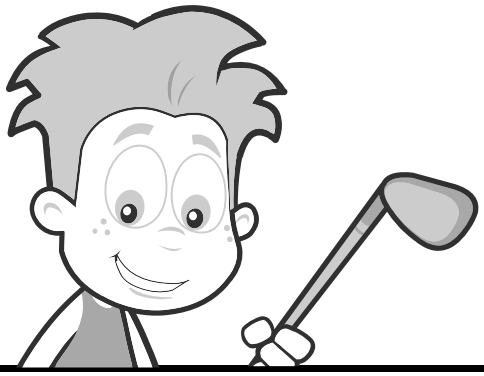

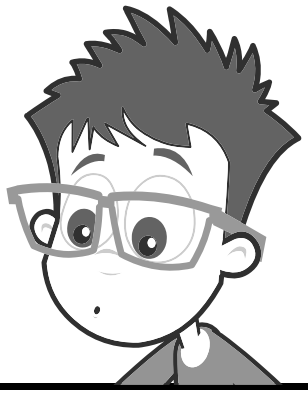

© Edmentum

# Time Keeps on Slipping

**Activity Sheet**

Name: _____ Class: _____

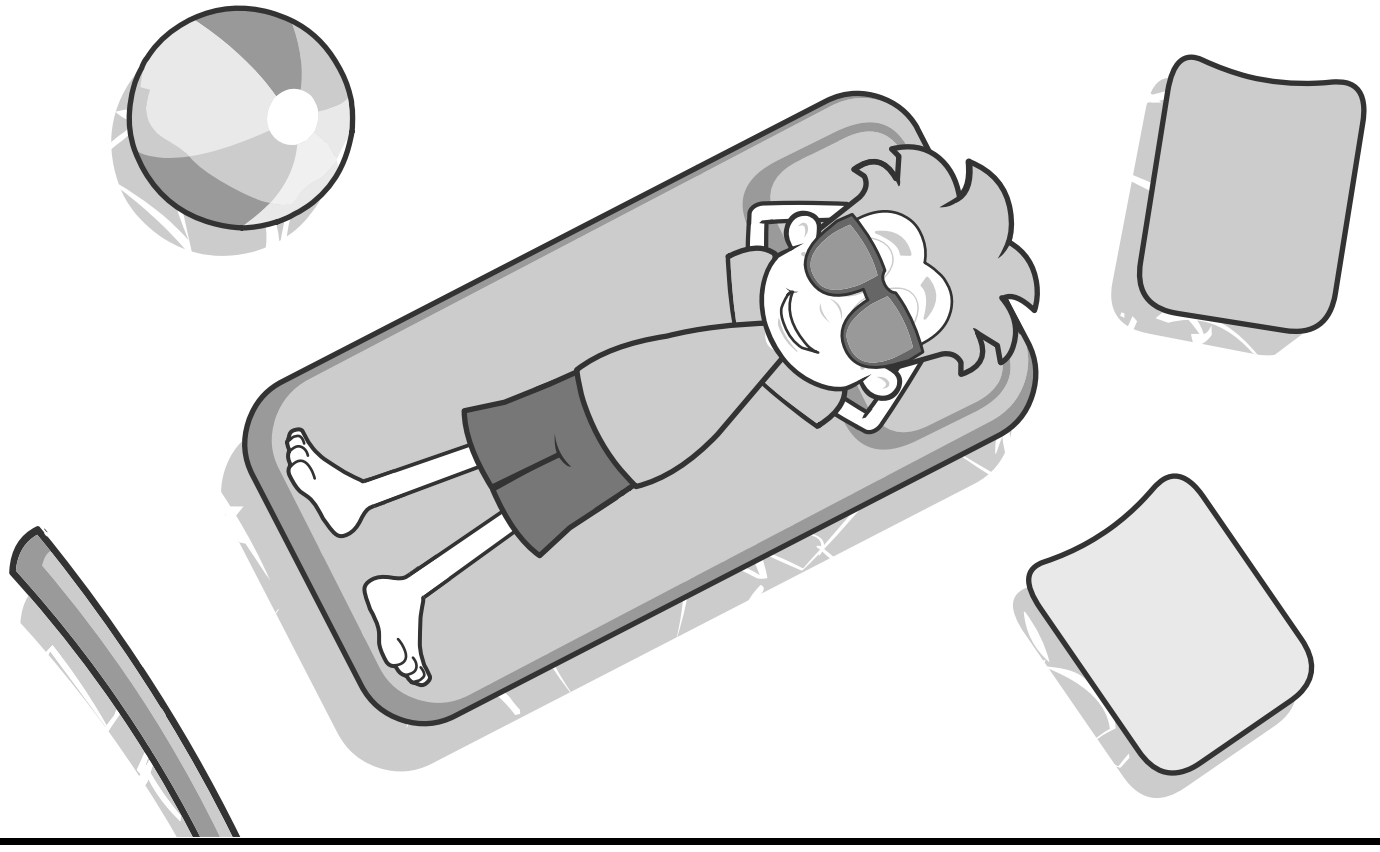

Complete the table.

| | Start Time | End Time | Elapsed Time |
|---|---|---|---|
| 1 | 7:30 a.m. | 9:27 a.m. | |
| 2 | 1:47 p.m. | | 3 hours 15 minutes |
| 3 | | 12:35 p.m. | 4 hours 13 minutes |
| 4 | | 6:18 p.m. | 4 hours 8 minutes |
| 5 | 8:25 p.m. | | 2 hour 50 minutes |
| 6 | 3:14 p.m. | | 5 hours 28 minutes |
| 7 | 8:32 a.m. | 9:50 p.m. | |
| 8 | | 11:54 a.m. | 1 hour 52 minutes |
| 9 | 11:30 a.m. | 4:15 p.m. | |
| 10 | 12:55 p.m. | 2:16 p.m. | |

© Edmentum

# Time Keeps on Slipping - **Answer Key**

**Activity Sheet**

Name: _____ Class: _____

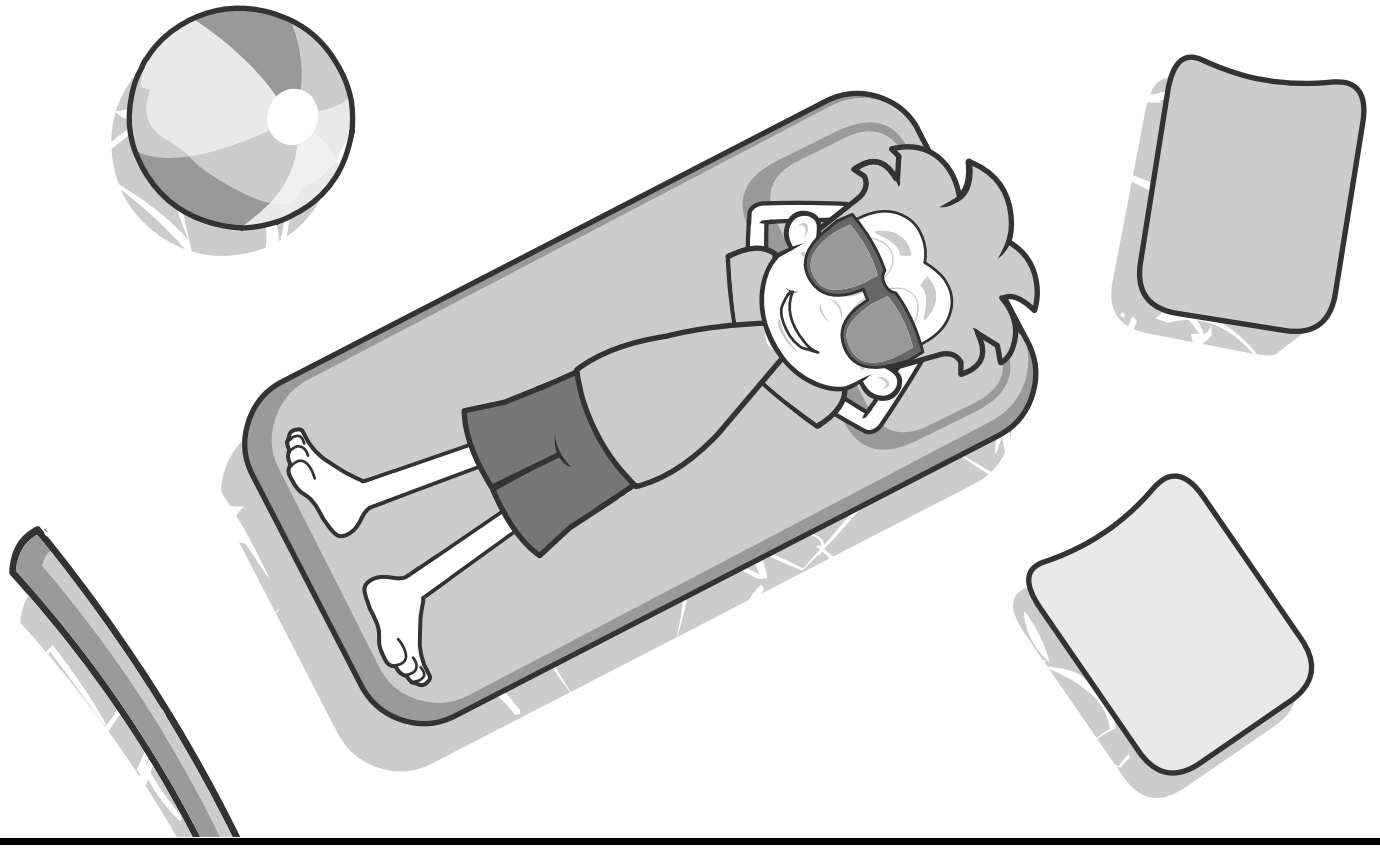

Complete the table.

| | Start Time | End Time | Start Time |
|---|---|---|---|
| 1 | 7:30 a.m. | 9:27 a.m. | **1 hour 57 minutes** |
| 2 | 1:47 p.m. | **5:02 p.m.** | 3 hours 15 minutes |
| 3 | **8:22 a.m.** | 12:35 p.m. | 4 hours 13 minutes |
| 4 | **2:10 p.m.** | 6:18 p.m. | 4 hours 8 minutes |
| 5 | 8:25 p.m. | **11:15 p.m.** | 2 hour 50 minutes |
| 6 | 3:14 p.m. | **8:42 p.m.** | 5 hours 28 minutes |
| 7 | 8:32 a.m. | 9:50 p.m. | **13 hours 18 minutes** |
| 8 | **10:02 a.m.** | 11:54 a.m. | 1 hour 52 minutes |
| 9 | 11:30 a.m. | 4:15 p.m. | **4 hours 45 minutes** |
| 10 | 12:55 p.m. | 2:16 p.m. | **1 hour 21 minutes** |

© Edmentum

# Twin Peaks
**Activity Sheet**

Name: _____ Class: _____

Put a check mark next to the shape with the correct line of symmetry.

1
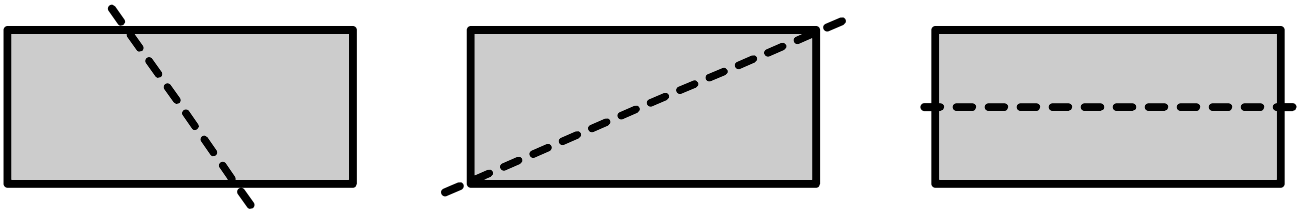

2
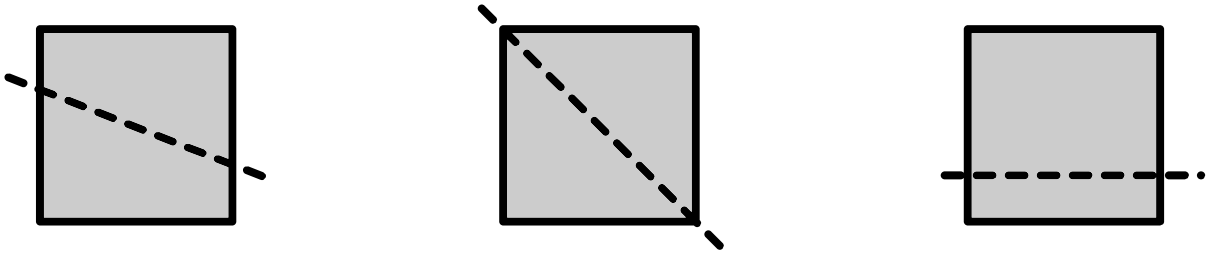

3
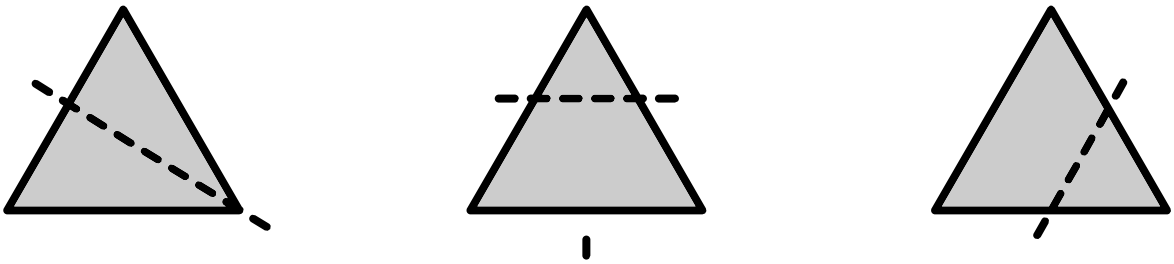

4
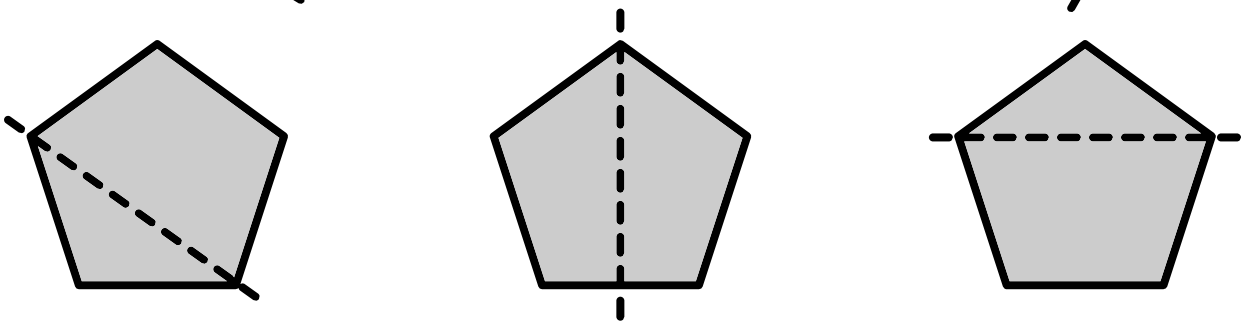

5
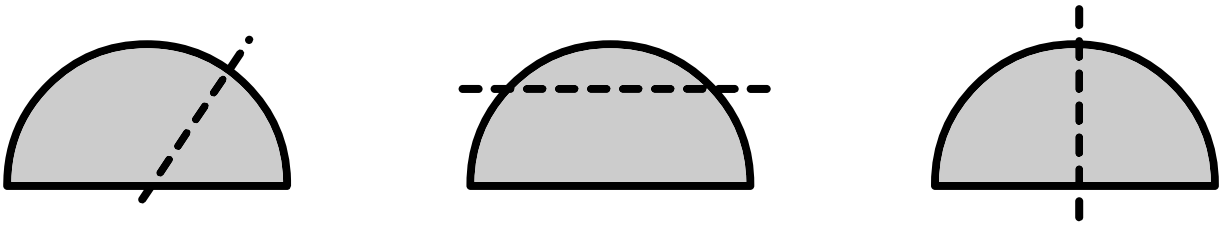

6
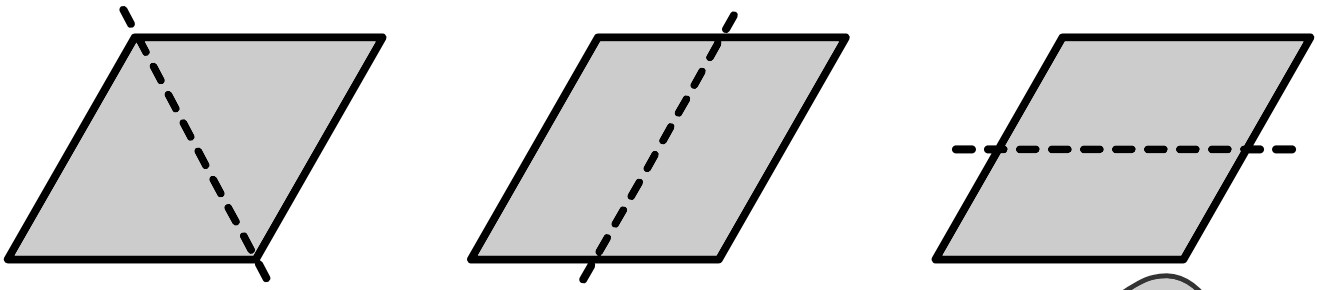

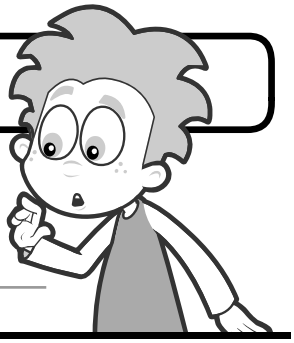

Sten can't remember what line symmetry means.
Write the definition of line symmetry in the space below.

_____

_____

© Edmentum

# Twin Peaks - Answer Key

**Activity Sheet**

Name: _____ Class: _____

Put a check mark next to the shape with the correct line of symmetry.

1
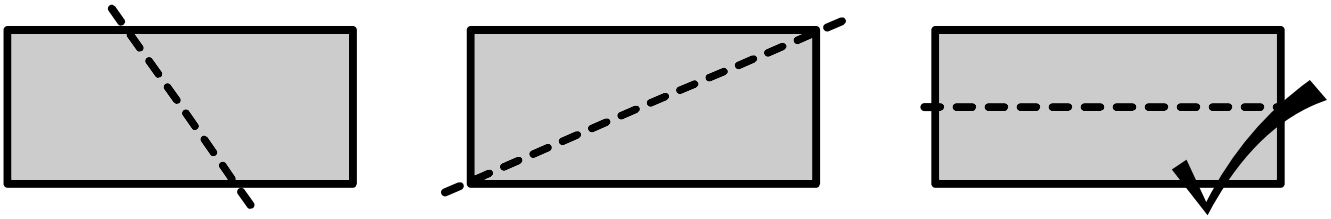

2
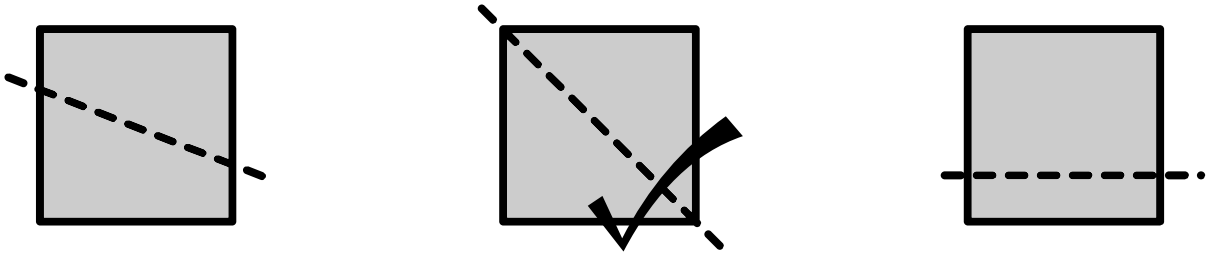

3
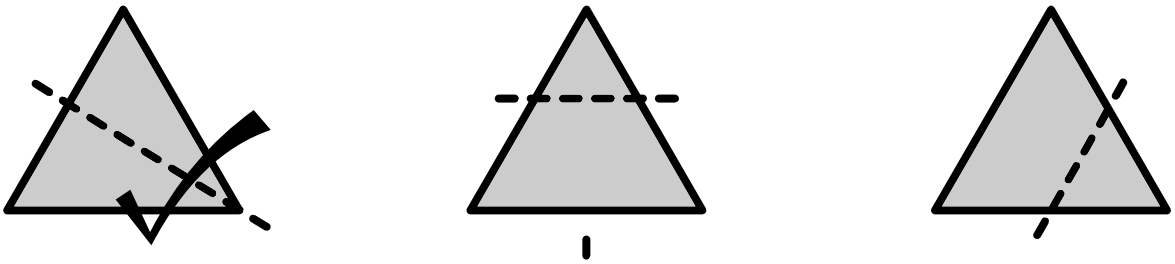

4
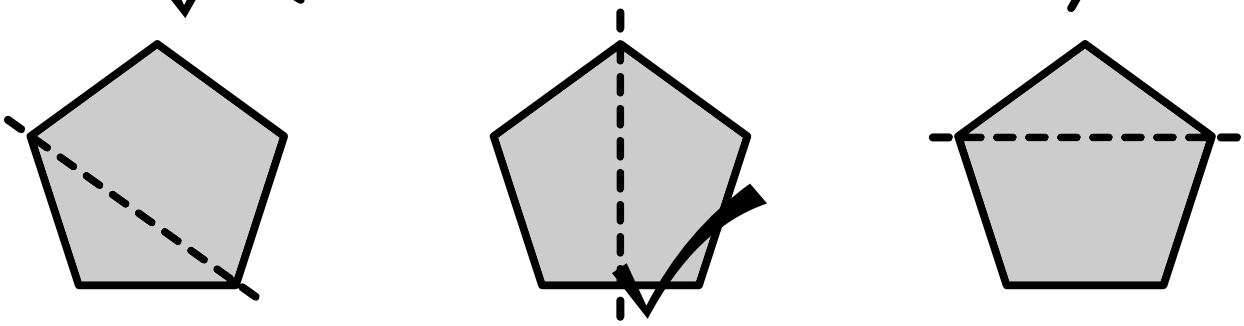

5
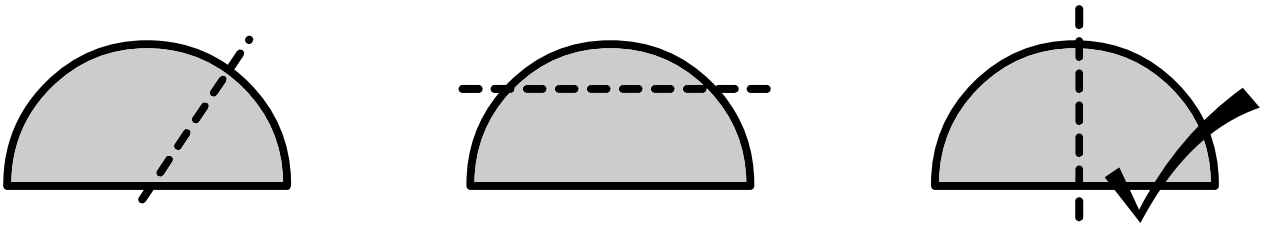

6
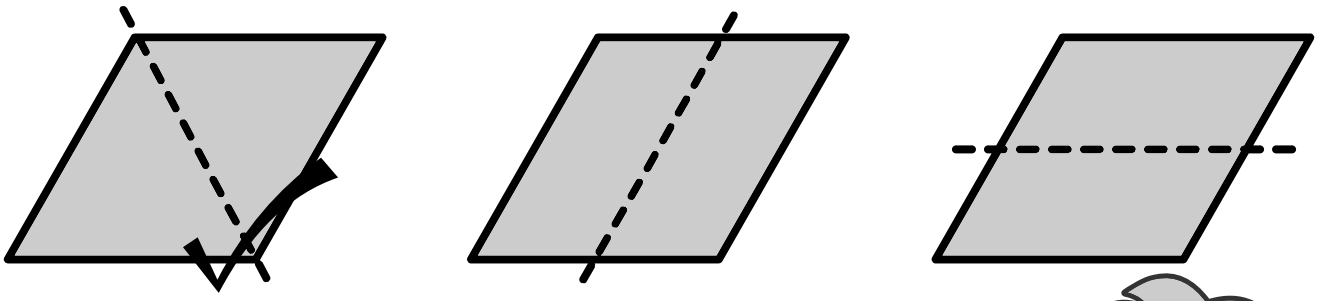

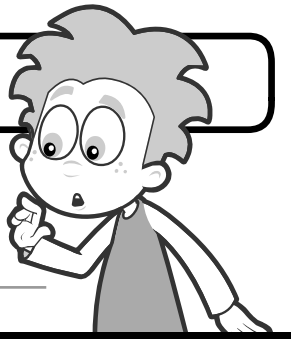

Sten can't remember what line symmetry means.
Write the definition of line symmetry in the space below.

**A shape has line symmetry when one half of it is a mirror image of the other half.**

© Edmentum

# Reading and Literacy

Name: _____ Class: _____

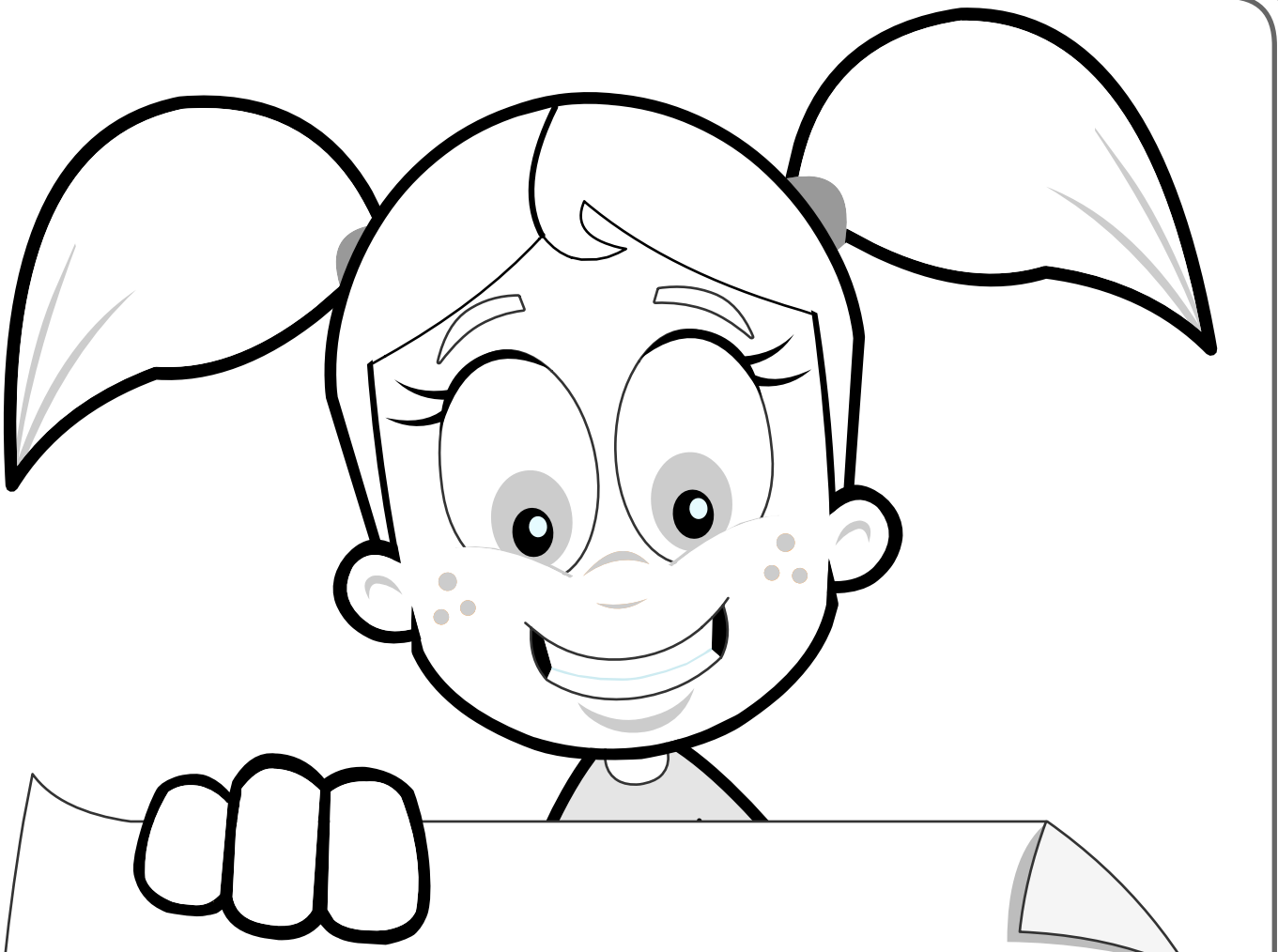

Reading is the best subject at school, because it gives me a chance to get lost in new worlds and learn new things. We read lots of different stories, articles, poems, and drama. I never know where my imagination might take me!

For example, for Black History Month, I learned all about Rosa Parks. We read an article about her that said she was a leader for the civil rights movement. She refused to give up her seat to a white man on a public bus. I didn't know that before I read about her.

Another time, we read a poem called "My Shadow." I learned all about how poets use meter and rhythm. They do this to make their poems sound musical. I started thinking about my own shadow and how it seems to follow me around. It was fun to imagine my shadow as my best friend who is always with me.

There are a lot of subjects at school that I enjoy. Art, science, and math are all fun. But right now reading is my favorite and I don't think that will change for a long time!

© EducationCity.com
This may be reproduced for class use within current subscriber institutions.

Name: _____ Class: _____

# How Does Klara Use Reasons and Evidence to Support the Text?

## Klara's Key Point

## Klara's Reason or Evidence

1

## Klara's Reason or Evidence

2

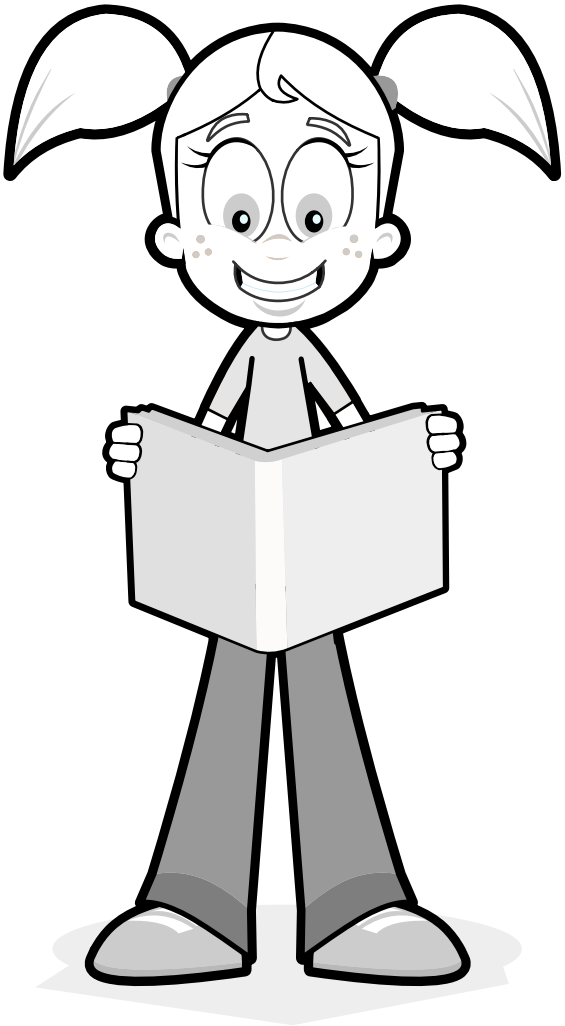

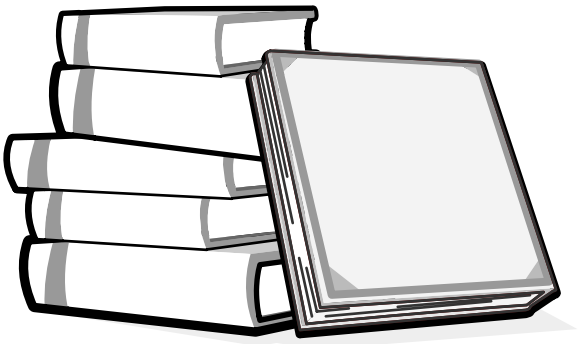

© Edmentum

# Electrifying Essays - **Answer Key**

**Activity Sheet**

Name: _____ Class: _____

## How Does Klara Use Reasons and Evidence to Support the Text?

**Klara's Key Point**

Reading is the best subject at school.

**Klara's Reason or Evidence**

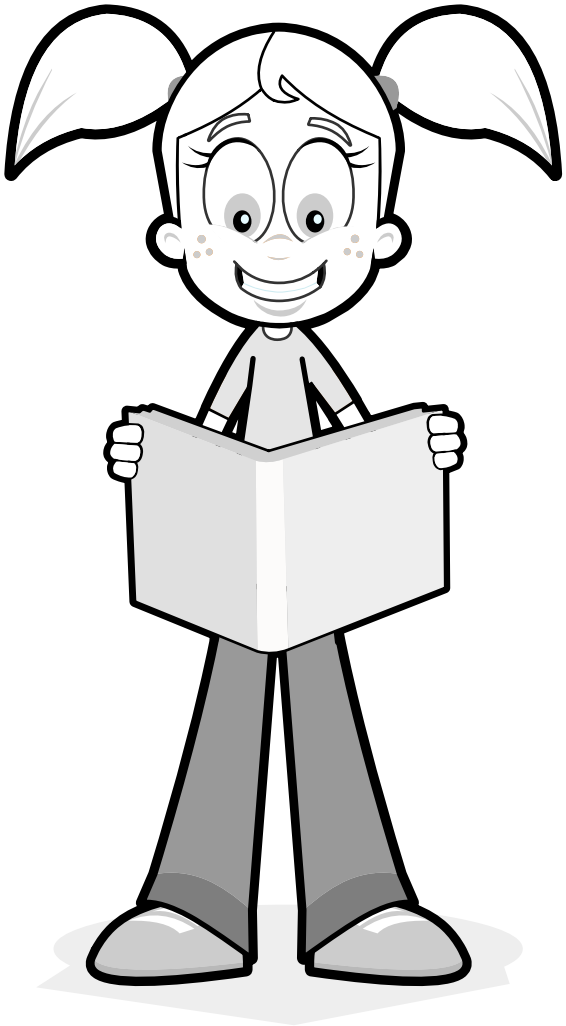

1 Klara said that she learns new things, like about Rosa Parks and civil rights movements.

**Klara's Reason or Evidence**

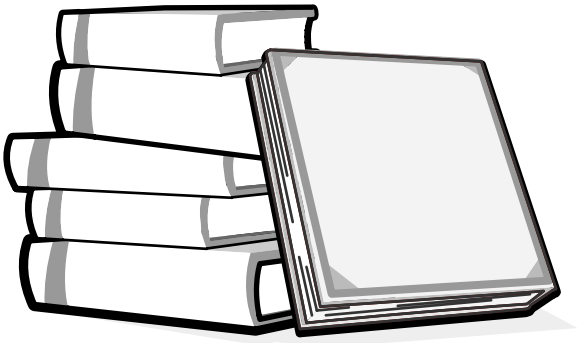

2 Klara said that poems like "My Shadow" let her imagination run free. She also learned about meter and rhythm.

© Edmentum

# Fact Finder
**Activity Sheet**

Name: _____ Class: _____

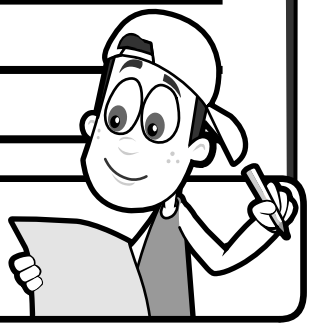

Look at Stig and Rosa's graphic organizer about the school addition.
They made the organizer after they read all their sources.
Think about the two texts you read in the Activity.
Add one detail from the texts to the "For" side and one to the "Against" side.

## For

- It will make classes smaller so kids can get more attention from the teacher.
- We will save money because we won't have to bus the students to different schools.
- It is cheaper than building a new school.
- _____

## Against

- It will cost the school district more money.
- Construction will interrupt the learning at the school.
- It will cover up some existing playground space.
- _____

What do you think? Should the school expand the building?
Use the details above and your own ideas to write a paragraph for or against the expansion.

© Edmentum

# Fact Finder - **Answer Key**

**Activity Sheet**

Name: _____ Class: _____

Look at Stig and Rosa's graphic organizer about the school addition.
They made the organizer after they read all their sources.
Think about the two texts you read in the Activity.
Add one detail from the texts to the "For" side and one to the "Against" side.

| For | Against |
|---|---|
| ● It will make classes smaller so kids can get more attention from the teacher. | ● It will cost the school district more money. |
| ● We will save money because we won't have to bus the students to different schools. | ● Construction will interrupt the learning at the school. |
| ● It is cheaper than building a new school. | ● It will cover up some existing playground space. |
| ● **The district will build new sports fields.** | ● **The school is already very large.** |

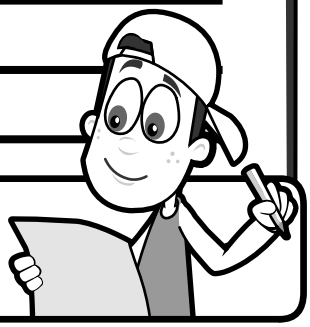

What do you think? Should the school expand the building?
Use the details above and your own ideas to write a paragraph for or against the expansion.

**RUBRIC**

**3 points: Clearly states a position, uses several details to support the position, and has an opening and closing sentence.**

**2 points: Clearly states a position, uses only one detail to support the position, and has either an opening or closing sentence.**

**1 point: Fails to sate a position, uses one or no details, and fails to include and opening or closing sentence.**

**0 points: Writing is not on topic or the student fails to complete the assignment.**

© Edmentum

# Manu in the Mirror

**Activity Sheet**

Name: _____ Class: _____

Cut out the puzzle pieces.
Read the words and look at the pictures.
Put the antonym pairs together to make a puzzle.
There are six puzzles to complete.

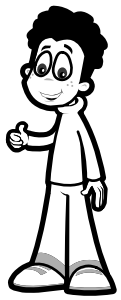

stand

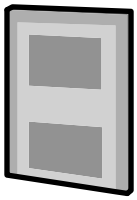

shut

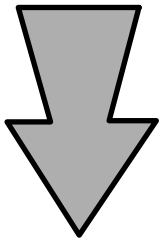

down

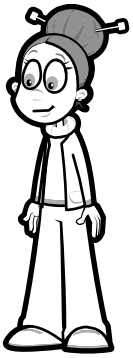

tall

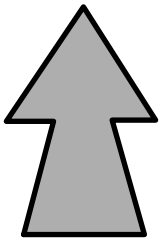

up

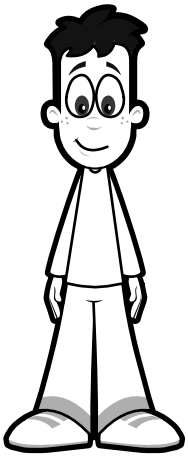

front

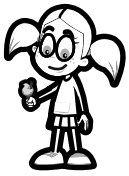

short

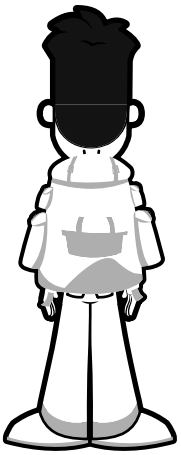

back

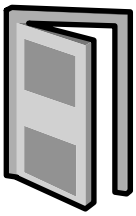

open

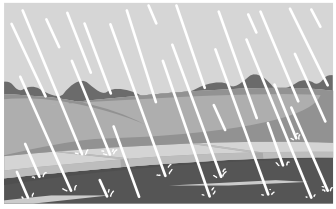

wet

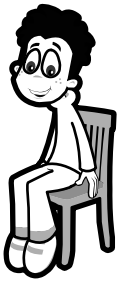

sit

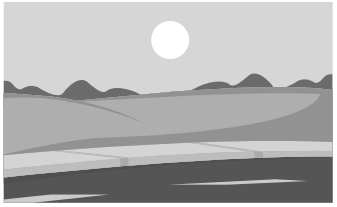

dry

© Edmentum

# Manu in the Mirror - **Answer Key**

**Activity Sheet**

Name: _____ Class: _____

Cut out the puzzle pieces.

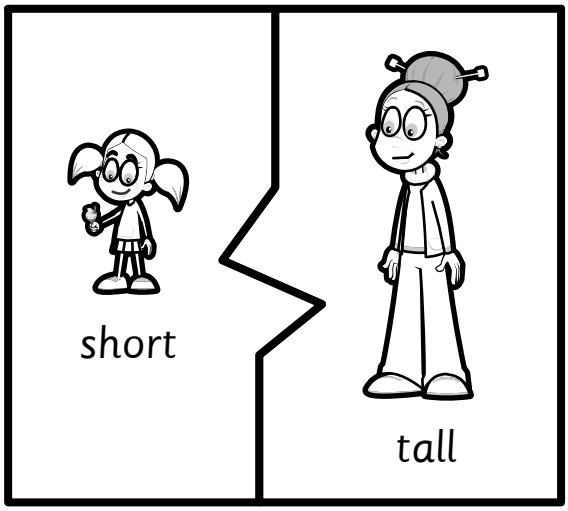

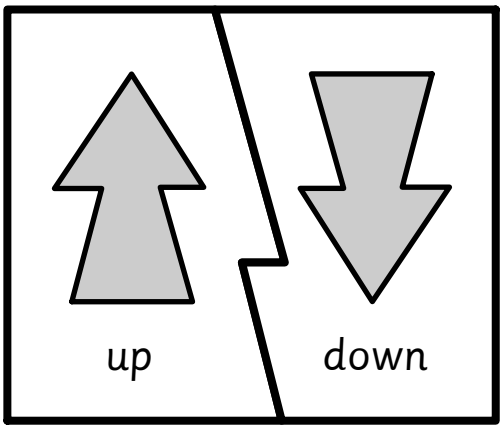

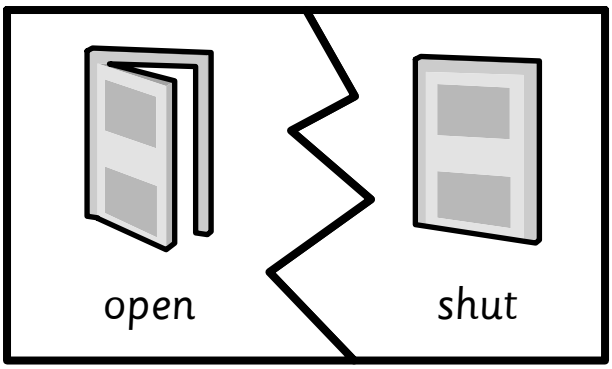

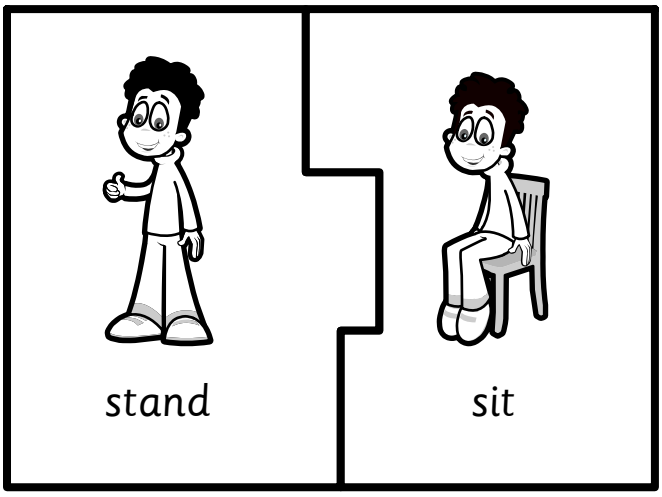

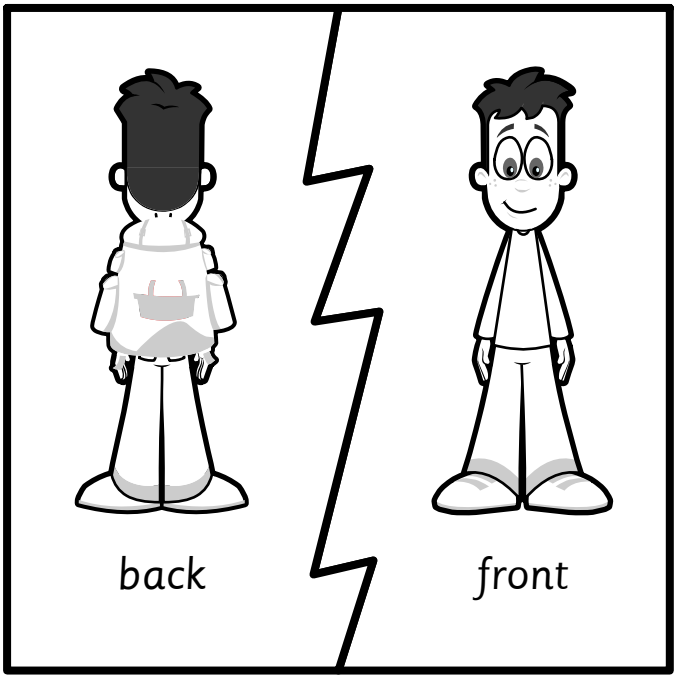

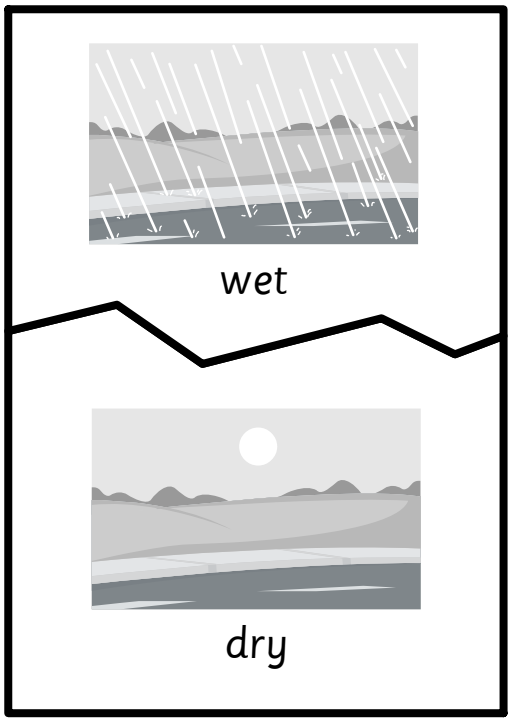

Read the words and look at the pictures.
Put the antonym pairs together to make a puzzle.
There are six puzzles to complete.

© Edmentum

# Mystery Manor
**Activity Sheet**

Name: _____ Class: _____

Read each word.
Look at the letter given and think of a synonym that begins with that letter.

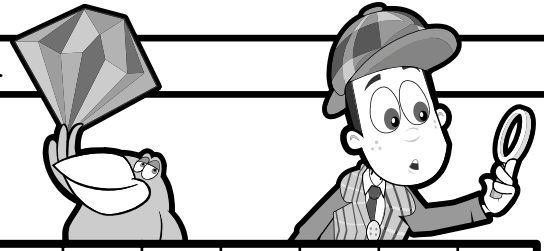

Write the synonym on the line.

1. mad **a**
2. talk **c**
3. laugh **g**
4. cheerful **h**
5. start **b**
6. touch **f**
7. big **l**
8. throw **t**
9. ill **s**
10. trash **g**
11. small **l**
12. cry **w**

Now search for the synonyms in the puzzle below.

| | | | | | | | | | | | | | | |
|---|---|---|---|---|---|---|---|---|---|---|---|---|---|---|
| e | y | q | l | b | e | h | u | v | s | h | w | c | i | k |
| b | q | r | e | u | g | p | y | s | w | c | a | e | k | p |
| c | c | g | e | k | a | q | o | z | r | l | v | p | e | d |
| k | i | w | f | u | b | t | i | q | b | v | q | q | p | p |
| n | m | o | a | c | r | y | k | a | c | t | y | b | d | y |
| k | b | x | h | b | a | y | r | y | f | l | t | w | r | e |
| r | l | y | r | h | g | u | o | g | v | g | d | e | l | n |
| g | i | g | g | l | e | q | o | h | n | c | f | t | d | w |
| p | j | y | u | c | l | l | t | g | z | a | t | b | k | b |
| s | q | f | o | u | b | k | w | j | a | i | p | o | x | x |
| i | u | i | g | n | z | z | h | y | l | j | i | b | q | p |
| c | r | e | e | n | o | v | r | a | j | p | w | e | z | v |
| k | h | r | e | g | r | a | l | k | c | u | i | d | b | d |
| j | c | h | a | t | f | d | g | z | o | u | q | d | g | j |
| z | z | m | m | n | e | q | a | e | p | k | a | s | o | c |

© Edmentum

# Mystery Manor - Answer Key

**Activity Sheet**

Name: _____ Class: _____

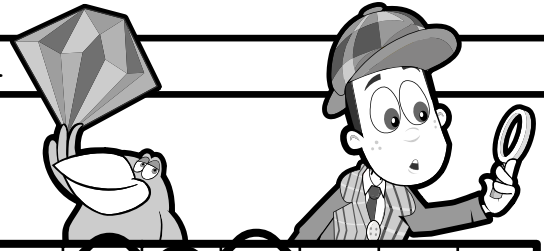

Read each word.
Look at the letter given and think of a synonym that begins with that letter.
Write the synonym on the line.

| | | | | | | | | | |
|---|---|---|---|---|---|---|---|---|---|
| 1 | mad | angry | 5 | start | begin | 9 | ill | sick |
| 2 | talk | chat | 6 | touch | feel | 10 | trash | garbage |
| 3 | laugh | giggle | 7 | big | large | 11 | small | little |
| 4 | cheerful | happy | 8 | throw | toss | 12 | cry | weep |

Now search for the synonyms in the puzzle below.

| | | | | | | | | | | | | | | |
|---|---|---|---|---|---|---|---|---|---|---|---|---|---|---|
| e | y | q | l | b | e | h | u | v | s | h | w | c | i | k |
| b | q | r | e | u | g | p | y | s | w | c | a | e | k | p |
| c | c | g | e | k | a | q | o | z | r | l | v | p | e | d |
| k | i | w | f | u | b | t | i | q | b | v | q | q | p | p |
| n | m | o | a | c | r | y | k | a | c | t | y | b | d | y |
| k | b | x | h | b | a | y | r | y | f | l | t | w | r | e |
| r | l | y | r | h | g | u | o | g | v | g | d | e | l | n |
| g | i | g | g | l | e | q | o | h | n | c | f | t | d | w |
| p | j | y | u | c | l | l | t | g | z | g | t | b | k | b |
| s | q | f | o | u | b | k | w | j | q | i | p | o | x | x |
| i | u | i | g | n | z | z | h | y | l | j | i | b | q | p |
| c | r | e | e | n | o | v | r | a | j | p | w | e | z | v |
| k | h | r | e | g | r | a | l | k | c | u | i | d | b | d |
| j | c | h | a | t | f | d | g | z | o | u | q | d | g | j |
| z | z | m | m | n | e | q | a | e | p | k | a | s | o | c |

© Edmentum

# Proverbial Comics

**Activity Sheet**

Name: _____ Class: _____

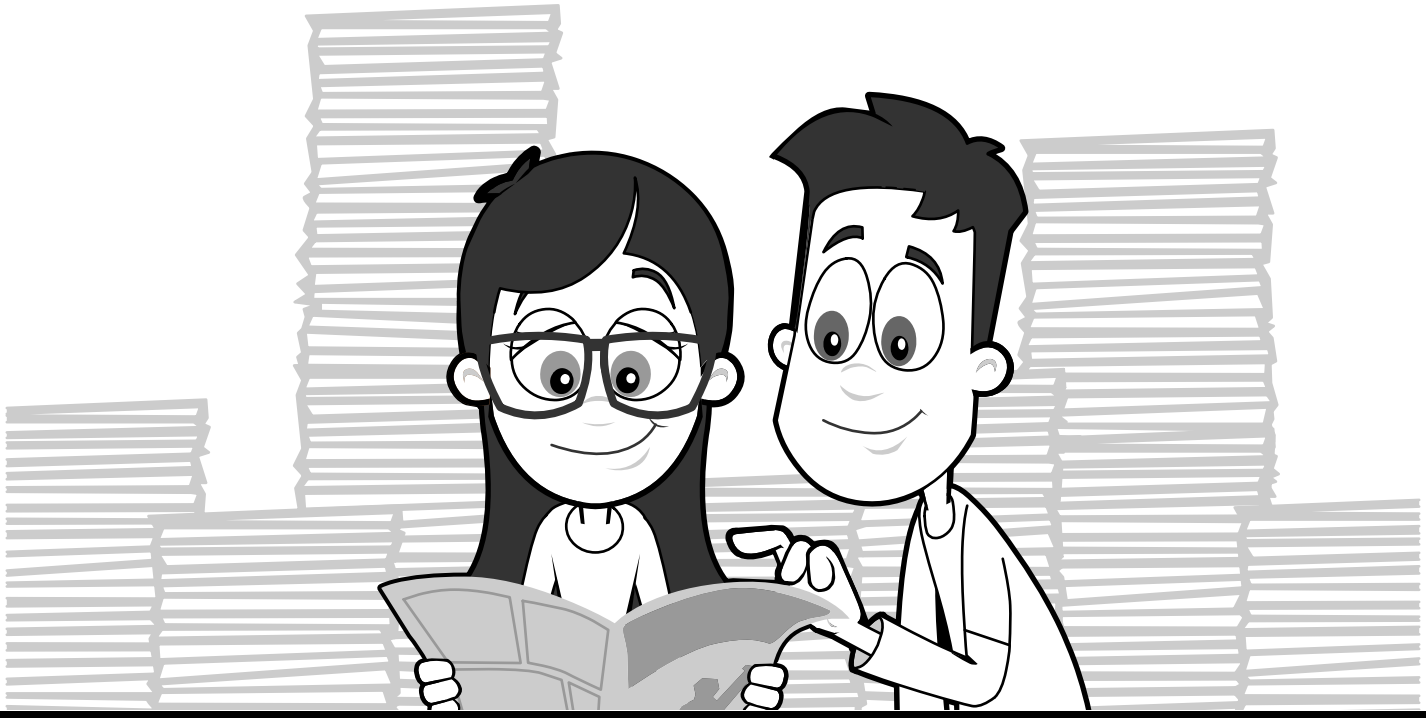

Underline the idiom, proverb, or adage.

1. Klara woke up feeling bright-eyed and bushy-tailed.
2. For Stig, winning an award was the icing on the cake.
3. Chip should keep quiet and let sleeping dogs lie.
4. Manu volunteered to help because actions speak louder than words.
5. Emma was on pins and needles waiting to hear if she won the election.
6. Mr. Card always bends over backwards to help his students.

Choose one of the idioms, proverbs, or adages from above and write its meaning in your own words.

Done

© Edmentum

# Proverbial Comics - Answer Key

**Activity Sheet**

Name: _____ Class: _____

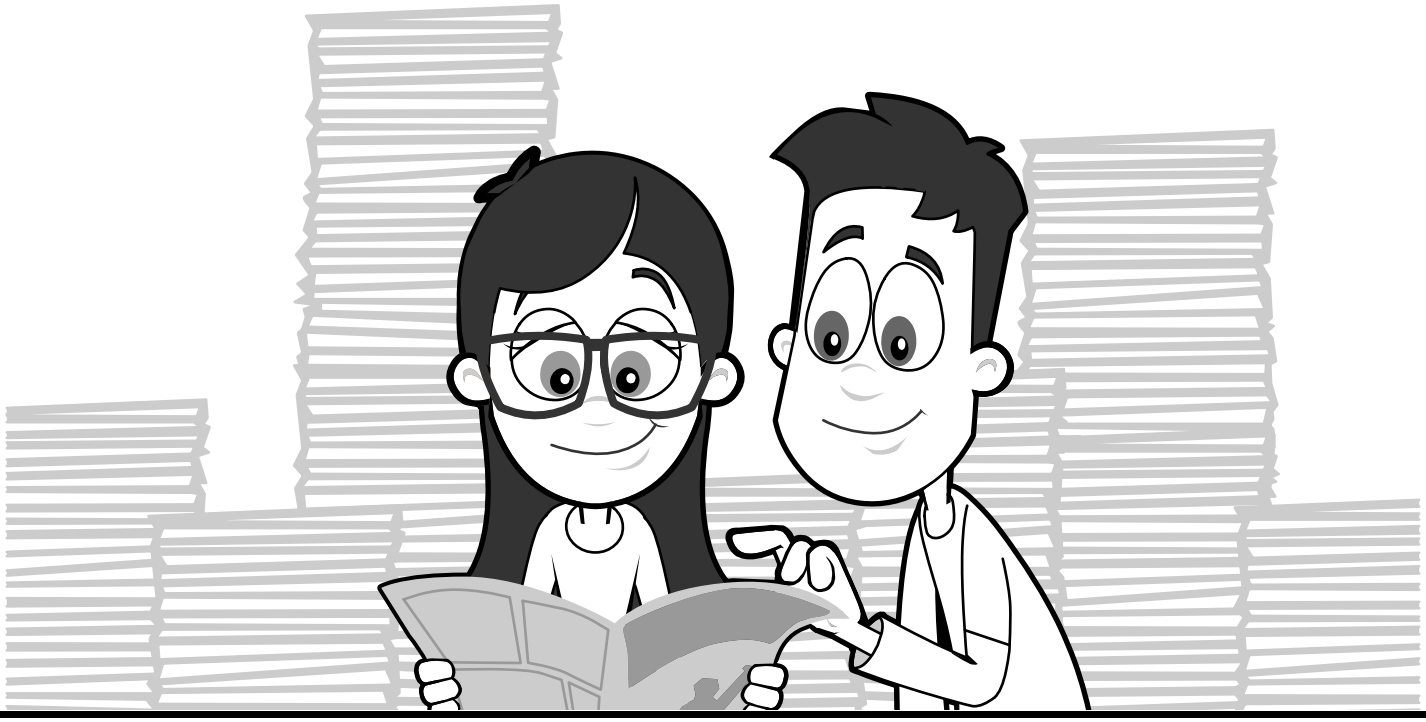

Underline the idiom, proverb, or adage.

1. Klara woke up feeling bright-eyed and bushy-tailed.
2. For Stig, winning an award was the icing on the cake.
3. Chip should keep quiet and let sleeping dogs lie.
4. Manu volunteered to help because actions speak louder than words.
5. Emma was on pins and needles waiting to hear if she won the election.
6. Mr. Card always bends over backwards to help his students.

Choose one of the idioms, proverbs, or adages from above and write its meaning in your own words.

**Accept all reasonable responses**

© Edmentum

# Spooky Stories
**Activity Sheet**

Name: _____ Class: _____

Complete the chart to compare and contrast first-person and third-person point of view.

| | First-Person Point of View | Third-Person Point of View |
|---|---|---|
| **Who tells the story?** | | |
| **What are clue words to look for?** | | |

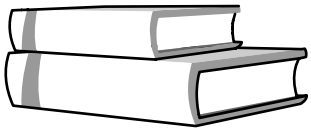

Write the beginning of a story told from first-person point of view.

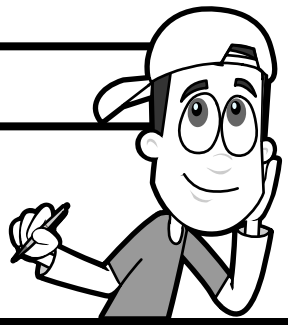

Write the beginning of the same story from third-person point of view.

© Edmentum

# Spooky Stories - **Answer Key**

**Activity Sheet**

Name: _____ Class: _____

Complete the chart to compare and contrast first-person and third-person point of view.

| | First-Person Point of View | Third-Person Point of View |
|---|---|---|
| Who tells the story? | a character | a narrator |
| What are clue words to look for? | I, me, mine, ours | they, them, he, she |

Write the beginning of a story told from first-person point of view.

It was a cold, brisk morning as I rode my bike down the street. I saw a leaf flutter to the ground and suddenly something hit me on the helmet. It was a nut. Why would a nut fall on my head?

Accept all reasonable responses | Suggested answers

Write the beginning of the same story from third-person point of view.

It was a cold, brisk morning as Stig rode his bike down the street. He saw a leaf flutter to the ground and suddenly something hit him on the helmet. It was a nut. "Why would a nut fall on my head?" he wondered.

Accept all reasonable responses | Suggested answers

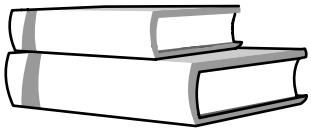

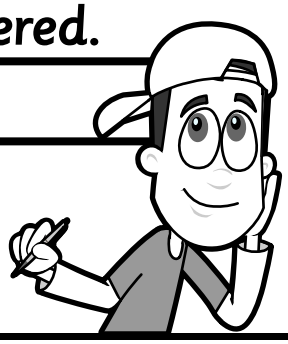

© Edmentum

# Weepers Creepers

**Activity Sheet**

Name: _____ Class: _____

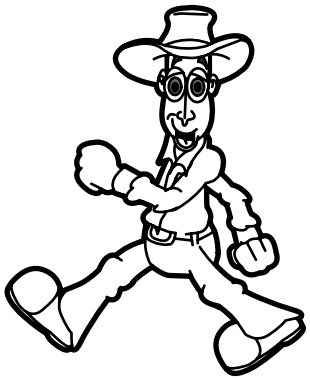

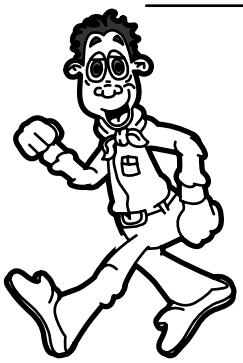

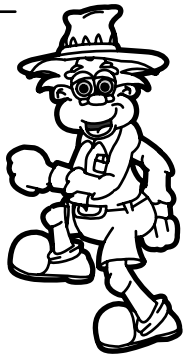

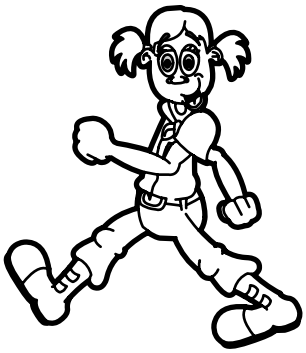

Create words by connecting all the Greek or Latin prefix to all of the base words.

## Prefix

| | | | | |
|---|---|---|---|---|
| bi | tele | trans | circum | auto |

| | | | | |
|---|---|---|---|---|
| fer | graph | navigate | sect | vision |

## Base word

Use the words you made to solve these riddles.

1. You might ask a famous person to write this :

2. You might do this to a piece of cake :

3. You do this when you change schools :

4. You may watch this after school :

5. You do this when you see a blocked road :

© Edmentum

# Weepers Creepers - Answer Key

**Activity Sheet**

Name: _____ Class: _____

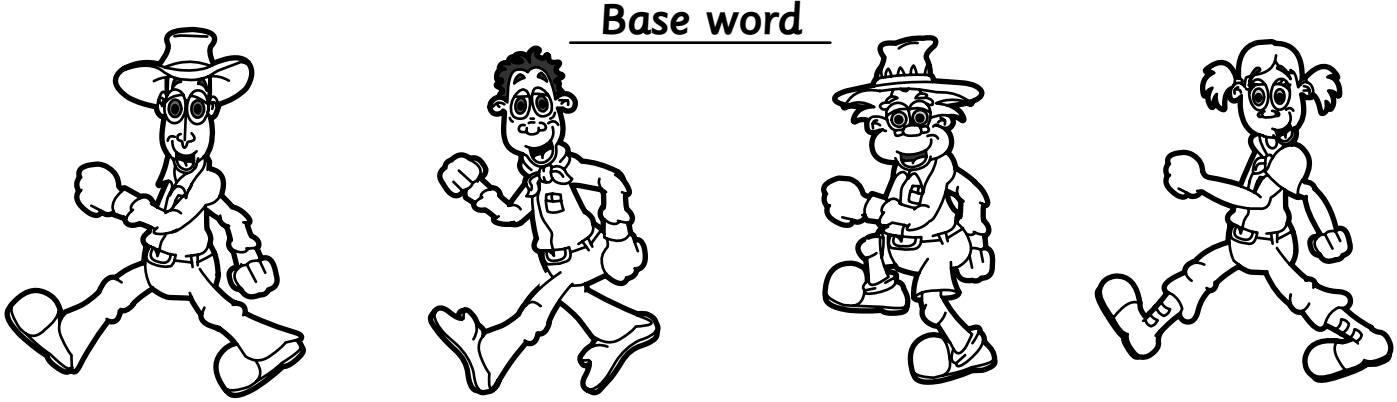

Create words by connecting all the Greek or Latin prefix to all of the base words.

**Prefix**

bi | tele | trans | circum | auto

fer | graph | navigate | sect | vision

**Base word**

Use the words you made to solve these riddles.

1. You might ask a famous person to write this :

**autograph**

2. You might do this to a piece of cake :

**bisect**

3. You do this when you change schools :

**transfer**

4. You may watch this after school :

**television**

5. You do this when you see a blocked road :

**circumnavigate**

© Edmentum